Road Rules Four

1) Which of the following would make it illegal for you to obtain a learners licence:

[A] You have a medical condition, but it is controlled with medication
[B] You are 75 years or older
[C] You had a licence suspended and the suspension period is not over
[D] All of the above

A B C D

---

2) Which one of the following is the recommended following distance:

[A] 10 seconds
[B] 6 seconds
[C] 8 seconds
[D] 2 seconds

A B C D

---

3) When are you expected to carry you learners licence:

[A] Whenever you are in a vehicle
[B] Whenever you are driving a vehicle
[C] Whenever you are driving a vehicle with passengers
[D] B and C above

A B C D

---

4) When you fill up with petrol you should:

[A] Leave the engine running while you are in the car
[B] Make sure the fuel cap is sealed before leaving
[C] Turn off the engine before putting petrol in the tank
[D] B and C above

A B C D

---

5) When approaching a pedestrian crossing, you should:

[A] Ignore it and keep driving if there is no sign of pedestrians
[B] Stop and wait for a crossing-guard to signal you to continue
[C] Slow down, wait for pedestrians to cross, then proceed cautiously
[D] None of the above

A B C D

---

6) When approaching an intersection and you wish to turn left or right:

[A] You should slow down, indicate in a timely manner
[B] You should maintain your current speed and then turn in your chosen direction
[C] You should observe your surrounding traffic, ensuring safe passage, then proceed
[D] A and C

A B C D

---

7) When approaching a four-way stop:

[A] The first vehicle to stop, should be the first to proceed, if safe to do so
[B] The person who indicates first, should be the first to proceed
[C] Slow your vehicle down and if safe to do so proceed
[D] Stop if you feel it is necessary

A B C D

---

8) When arriving at a traffic circle:

[A] Vehicles on your right, have right of way
[B] Vehicles on your left, have right of way
[C] Vehicles in the circle already, have right of way
[D] A and C above

A B C D

---

9) Which one of the following are not allowed on the freeway:

[A] Buses
[B] Motorcycles under 125 cc
[C] Tractor used for construction or maintenance
[D] Vehicles without a spare tyre

A B C D

---

10) The protocol immediately after you are involved in an accident is:

[A] Stop your vehicle, notify the authorities
[B] Assess if anyone has been injured
[C] If no one has been injured and its safe, remove vehicle if its obstructing traffic
[D] All of the above

A B C D
