Road Signs Seven

1)

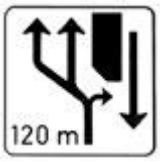

This sign illustrates which of the following:

[A] Freeway starts 120m ahead
[B] Freeway ends 120m ahead
[C] Diversion and addition of lanes in 120m
[D] Diversion and addition of lanes for 120m

A B C D

---

2)

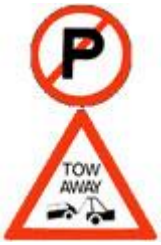

This sign illustrates which of the following:

[A] No parking and a vehicle tow away zone
[B] No parking of goods vehicles otherwise they will be towed
[C] Tow away zone for vehicles only
[D] Tow away zone for all vehicles

A B C D

---

3)

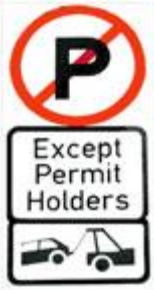

This sign illustrates which of the following:

[A] No parking and a vehicle tow away zone
[B] No parking of goods vehicles otherwise they will be towed
[C] Tow away zone for all vehicles except when permit is visible
[D] Tow away zone for all vehicles with permits

A B C D

---

4)

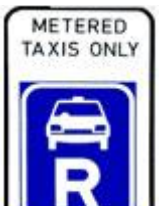

This sign illustrates which of the following:

[A] This area is reserved for taxis only
[B] Taxis permitted

[C] An important sign if you do not drive a taxi
[D] This area is reserved for taxis with meters only

A B C D

---

5)

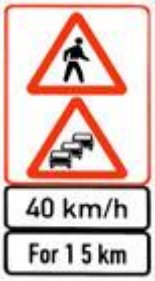

This sign illustrates which of the following:

[A] Winding road ahead for 15km vehicles travel at 40km/h
[B] Sharp bends ahead for 15km vehicles travel at 40km/h

[C] People ahead vehicles travel at 40km/h for 15km

[D] People and vehicles ahead for 15km vehicles travel at 40km/h

A B C D

---

6)

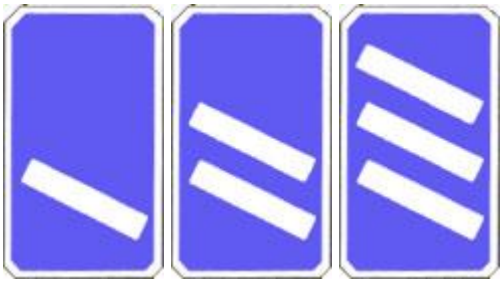

This sign illustrates which of the following:

[A] You should decrease the speed of your vehicle
[B] You should increase the speed of your vehicle

[C] Directs you to the nearest freeway turn off

[D] You should slow down if you plan to turn off the freeway

A B C D

---

7)

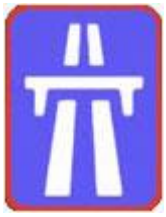

This sign illustrates which of the following:

[A] The end of a Dual-Carriageway
[B] The end of a Single-Carriageway
[C] The beginning of a Dual-Carriageway
[D] The beginning of a new Freeway

A B C D

8)

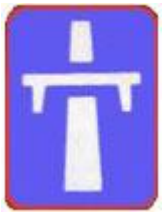

This sign illustrates which of the following:

[A] The end of a Dual-Carriageway
[B] The beginning of a Single-Carriageway
[C] The beginning of a Dual-Carriageway
[D] The end of a new Freeway

A B C D

---

9)

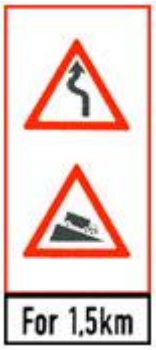

This sign illustrates which of the following:

[A] Winding road for 1.5 km all vehicles drive cautiously, Heavy vehicles engage lower gear
[B] Winding road for 1.5 km all vehicles drive cautiously

[C] Heavy vehicles for the next 1.5 km

[D] Winding and steep road for the next 1.5 km

A B C D

---

10)

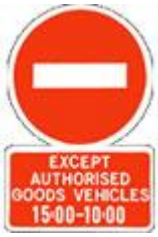

This sign illustrates which of the following:

[A] Access allowed for goods vehicles only
[B] Access allowed for all vehicles between the specified times
[C] Access allowed for all goods vehicles between the specified times
[D] Access forbidden for all vehicles at all times

A B C D