Road Signs Twenty

1)

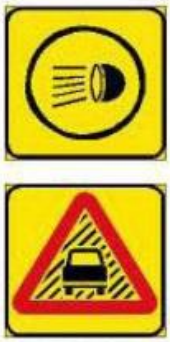

What does this sign indicate?

[A] Switch head lamps on, reduced visibility ahead
[B] Switch head lamps on

[C] Reduced visibility ahead

[D] None of the above

A B C D

---

2)

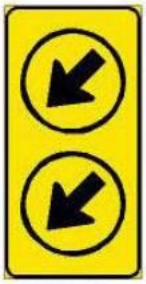

What does this sign indicate to motorists?:

[A] Stop your vehicle here
[B] Keep right

[C] Keep left

[D] A, B and C

A B C D

---

3)

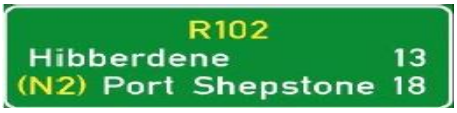

Which type of sign is this?:

[A] Stack-type direction
[B] Map-type advance trail blazer
[C] Advance trailblazer
[D] Confirmation

A B C D

---

4)

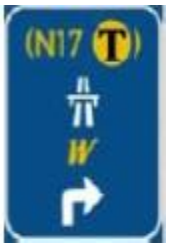

Which type of sign is this?:

[A] Confirmation
[B] Stack-type direction
[C] Cross route advance direction
[D] Advanced trail blazer

A B C D

---

5)

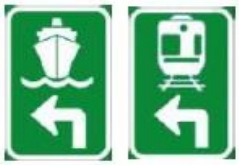

Which type of sign is this?:

[A] Advanced trail blazer
[B] Advanced transport trail blaze
[C] Cross route advance direction
[D] Confirmation

A B C D

---

6)

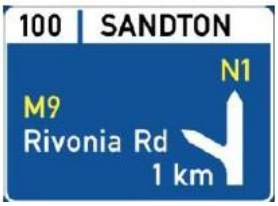

Which type of sign is this?:

[A] Stack-type direction
[B] Map-type advance trail blazer
[C] Advance trailblazer
[D] Advance exit direction

A B C D

---

7)

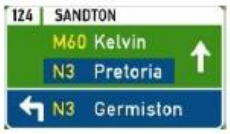

Which type of sign is this?:

[A] far side onramp direction
[B] Advance trailblazer
[C] Cross route advance direction
[D] Map-type advance trail blazer

A B C D

---

8)

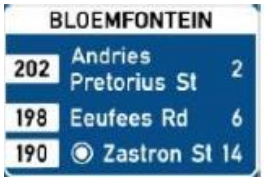

Which type of sign is this?:

[A] far side onramp direction
[B] Exit sequence
[C] Advance exit direction
[D] All of the above

A B C D

---

9)

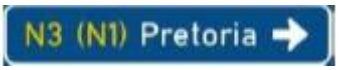

Which type of sign is this?:

[A] Exit sequence
[B] Finger post
[C] Finger board
[D] far side onramp direction

A B C D

---

10)

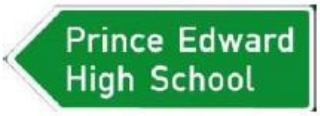

Which type of sign is this?:

[A] Exit sequence
[B] Finger control board
[C] Finger board
[D] Finger post

A B C D