Road Signs Sixteen

1)

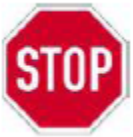

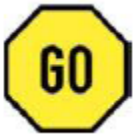

Which one of the following is correct when encountering this sign?

[A] Speed past
[B] Stop car and get out

[C] Stop if Stop sign is displayed or proceed with go if go is displayed

[D] None of the above

A B C D

---

2)

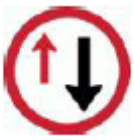

This sign tells motorists to:

[A] Yield to vehicles that are using the carriage way
[B] Dual carriage way ahead
[C] No entry sign
[D] None of the above

A B C D

---

3)

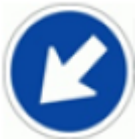

This sign tells motorists to:

[A] Stop
[B] Drive to the Left or Right of the obstruction as indicated
[C] Only drive on Left
[D] A and C

A B C D

---

4)

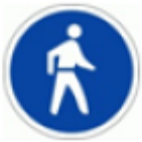

This sign indicates that:

[A] Anybody may use the road
[B] Only pedestrians are allowed to use this road

[C] Small cars may drive here
[D] None of the above

A B C D

---

5)

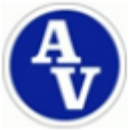

This sign indicates that:

[A] Only abnormal vehicles may use this road
[B] Anyone may drive here
[C] Only trucks may use this road
[D] Only Alien vehicles may drive here

A B C D

---

6)

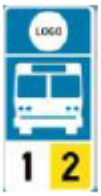

What does this sign indicate:

[A] Bus Stop & Drop lane, only busses with a valid disk allowed
[B] Only Taxi's may stop here
[C] Anyone may drive here
[D] None of the above

A B C D

---

7)

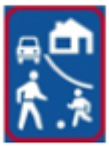

This sign illustrates:

[A] Right of way to pedestrians in the street
[B] Only small vehicles may drive slowly through here
[C] Drive slowly, give way to pedestrians
[D] A, B and C

A B C D

---

8)

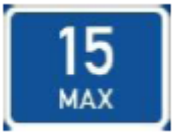

What does this sign show you?

[A] You must be older than 15 to enter
[B] No more than 15 cars allowed

[C] 15 min Max parking time allowed
[D] None of the above

A B C D

---

9)

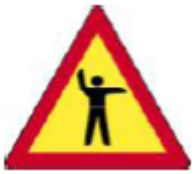

What does this sign warn motorists of?:

[A] A man in the road
[B] Traffic officer controlled stop ahead
[C] Pedestrian crossing ahead
[D] B and C

A B C D

---

10)

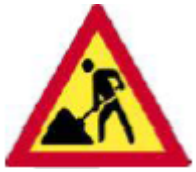

What does this sign warn motorists of?:

[A] Men on the road
[B] Reduce speed and look out for temporary roadwork's
[C] Men at work
[D] B and C above

A B C D