Road Signs One Print

1)

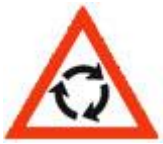

Which one of the following is correct when encountering this sign:

[A] Maintain speed and continue driving
[B] Decrease speed and give right of way to vehicles on your left
[C] Decrease speed and give right of way to vehicles on your right
[D] None of the above

A B C D

---

2)

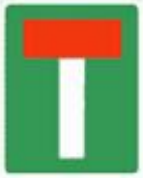

When encountering the above sign:

[A] Expect the current road to be a dead end
[B] Stop at the end of the current road
[C] Do not park your car at the end of the current road
[D] Proceed with caution to end of current road

A B C D

---

3)

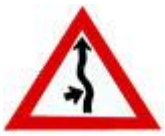

The above sign illustrates what?

[A] Expect concealed driveways ahead from the Right
[B] You should keep to the right when driving on the current road
[C] Expect uneven road ahead
[D] Expect concealed driveways ahead from the Left

A B C D

---

4)

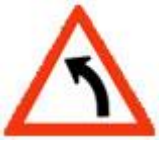

The above sign illustrates:

[A] There is a gentle curve to the left ahead
[B] You may only travel in the direction of the arrow
[C] There is a gentle curve from the left ahead
[D] There is a sharp curve to the left ahead

A B C D

5)

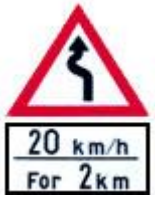

Which one of the following is correct when encountering this sign:

[A] You may not exceed 20km per hour

[B] You should maintain a speed of a minimum 20km per hour for the next 2km

[C] You may not exceed 20km per hour for the next 2 km as the road is windy

[D] A and C above

A B C D

---

6)

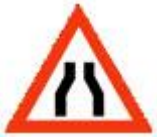

The above sign warns motorists of:

[A] The road narrows from the middle ahead

[B] The current lane becomes two ahead

[C] The road narrows from both sides ahead

[D] A and C

A B C D

---

7)

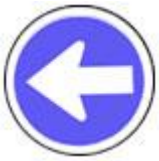

The above sign tells motorists to:

[A] Turn left if safe to do so

[B] Turn right if safe to do so

[C] Keep left

[D] Only turn left ahead

A B C D

---

8)

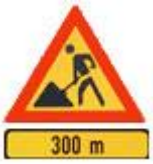

The above sign warns motorists of:

[A] Road works for the next 300m

[B] Men at work

[C] Expect delays ahead for 300m

[D] None of the above

A B C D

---

9)

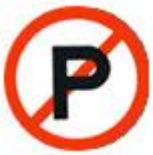

This sign indicates which of the following:

[A] No parking caution
[B] No Parking
[C] Park at own risk
[D] All of the above

A B C D

---

10)

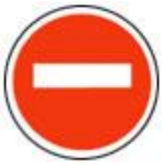

This sign indicates:

[A] No entry
[B] Enter at own risk
[C] Vehicles prohibited
[D] None of the above

A B C D